DEPARTMENT OF MATHEMATICS

GRADE 2

TERM-1, ACADEMIC YEAR 2018 – 19

Topic			Multiplication		
Grade	2	Section	A-Q	Date	December 2018
Student Name					

1. Write the missing numbers.

(a)

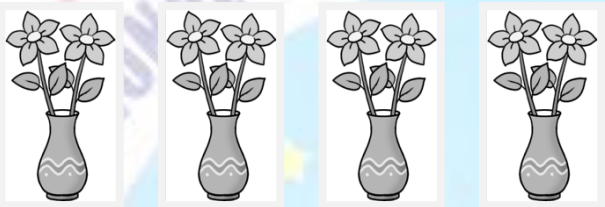

4 × 2 = ☐

(b)

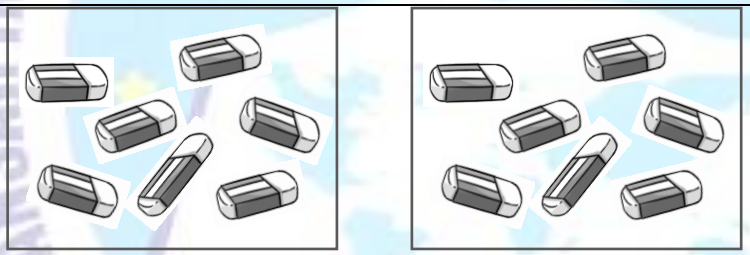

2 × 7 = ☐

(c)

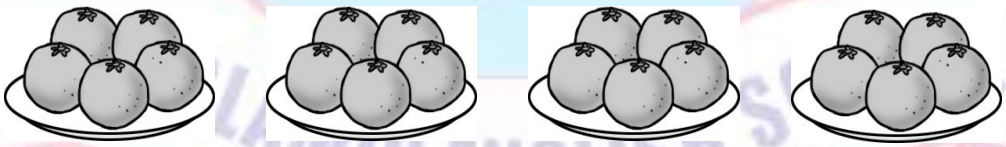

4 × 5 = ☐

(d)

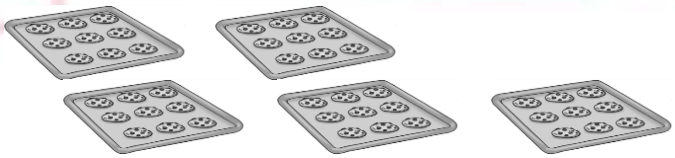

5 × 9 = ☐

(e)

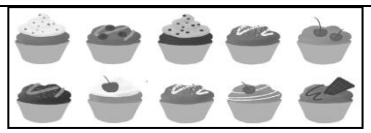
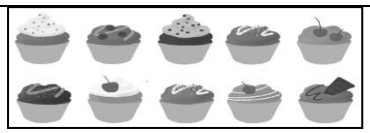
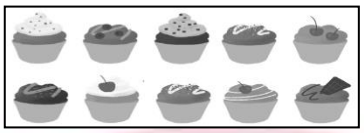

3 × 10 = ☐

(f)

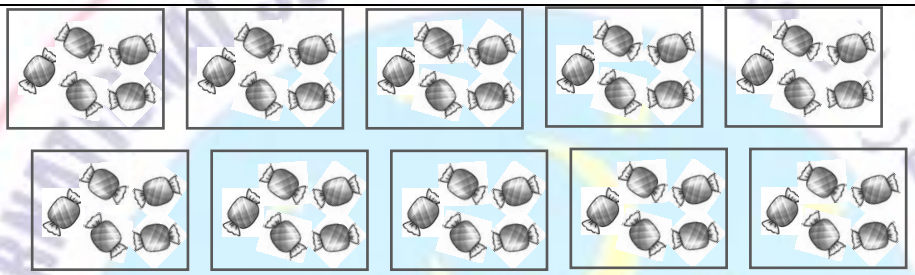

10 × 5 = ☐

(g)

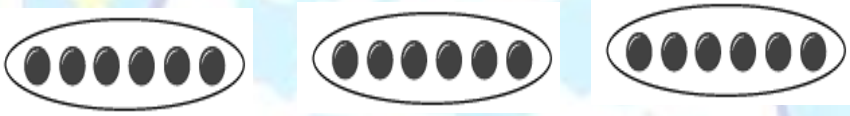

☐ × ☐ = ☐

(h)

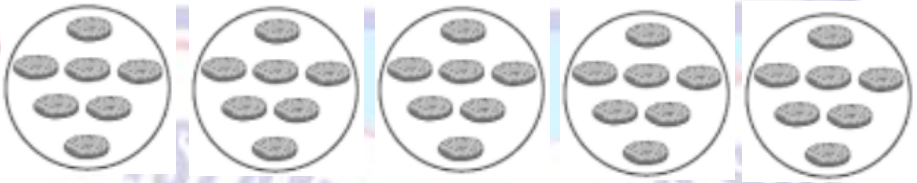

☐ × ☐ = ☐

(i)

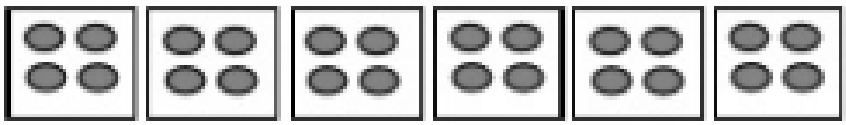

☐ × ☐ = ☐