DEPARTMENT OF MATH

GRADE 1

TERM-1, ACADEMIC YEAR 2018 – 19

Topic : Mass					
Grade	1	Section		Date	
Student Name					

Q1.

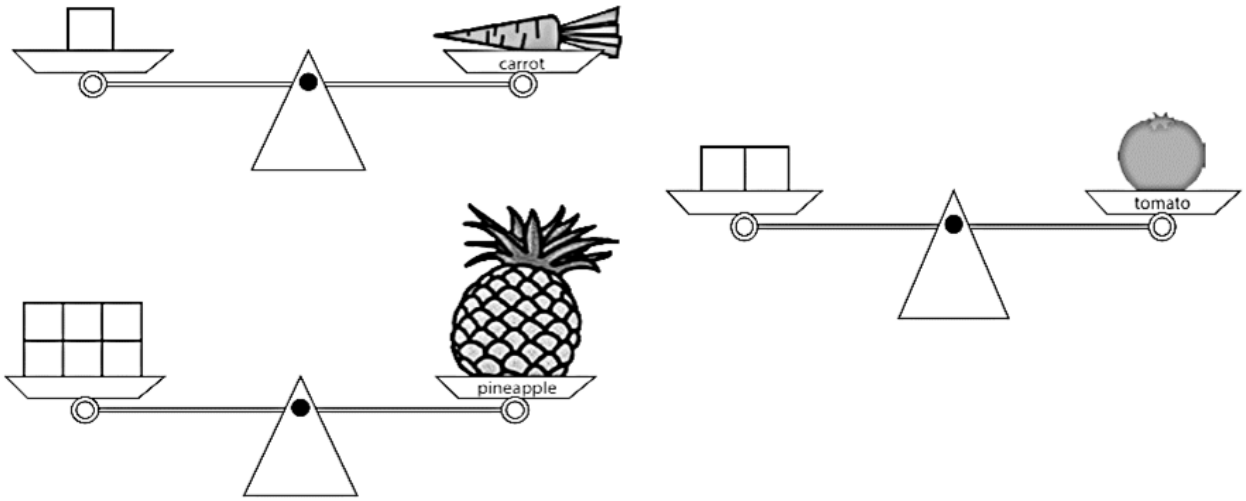

Fill in the blanks. Use the ☐ block as 1 unit of mass.

1. The mass of the pineapple is 6 units.
2. The mass of the carrot is 1 unit.
3. The mass of 1 tomato is 2 units.
4. The carrot is 1 unit lighter than the tomato.
5. Tomato is the heaviest vegetable.

Q2.

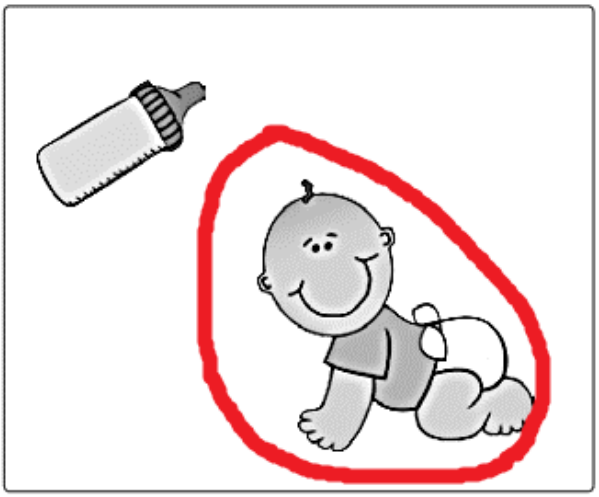

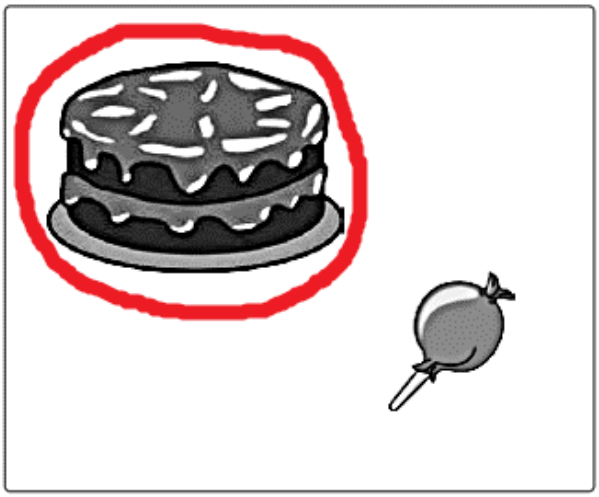

Circle the **heavier** object.

Q3.

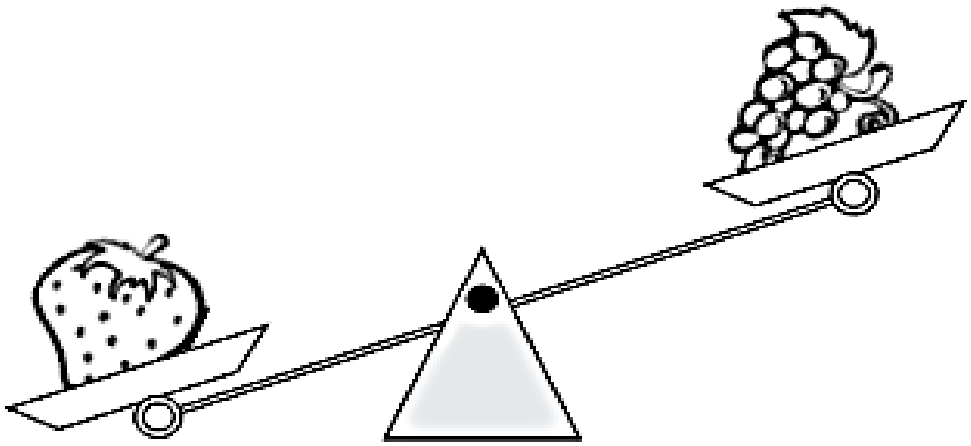

Fill in the blanks with **heavier than** or **lighter than.**

1. The strawberry is heavier than the grapes.

2. The grapes are lighter than the strawberry.